Name _____

Agriculture Counts A

Count and write the number.

1.

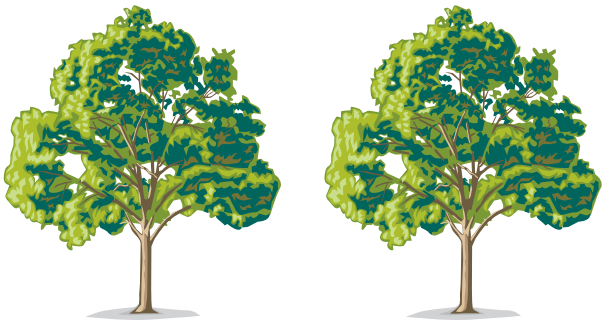

_____ trees

2.

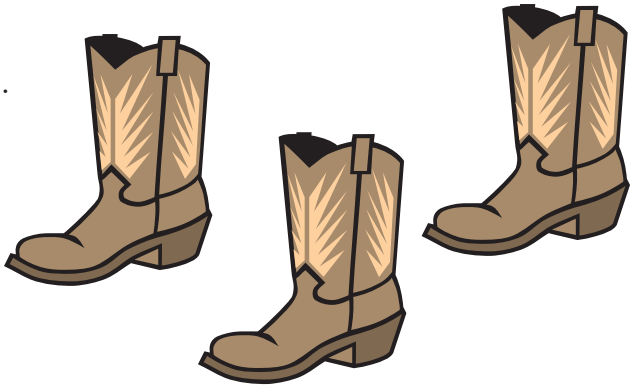

_____ boots

3.

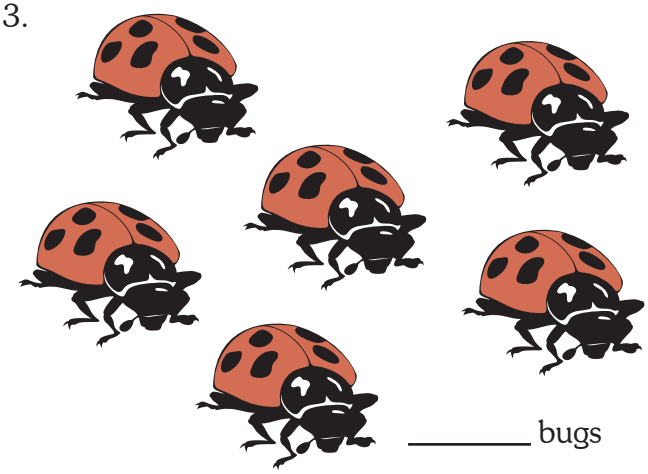

_____ bugs

4.

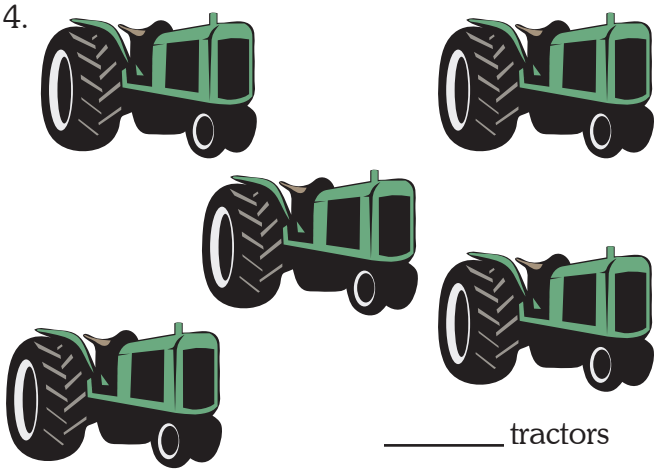

_____ tractors

5.

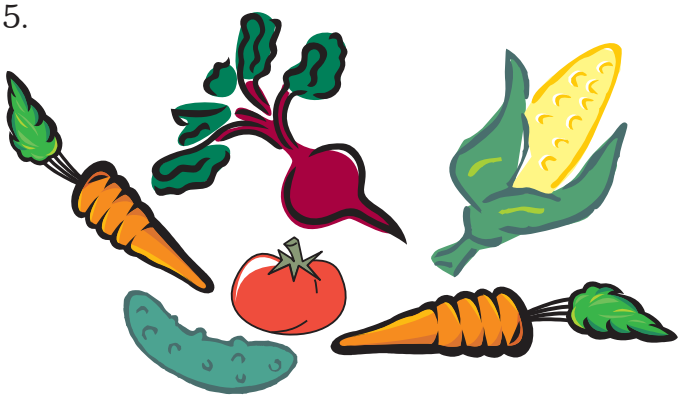

_____ vegetables

6.

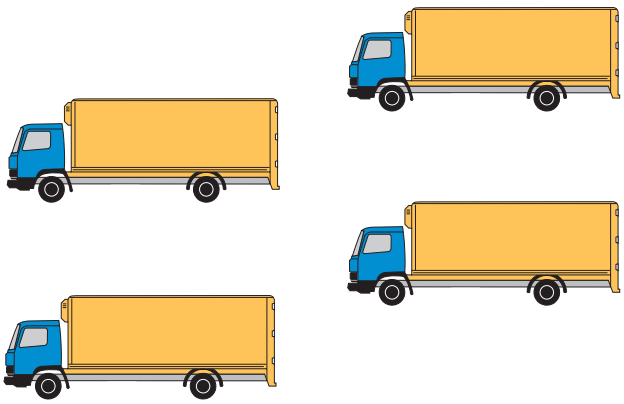

_____ trucks

Name _____

Agriculture Counts B

Count and write the number.

1.

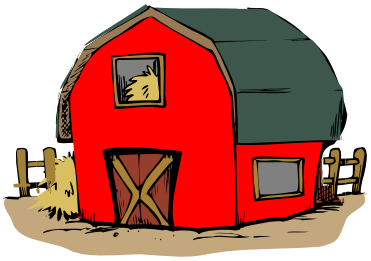

_____ barn

2.

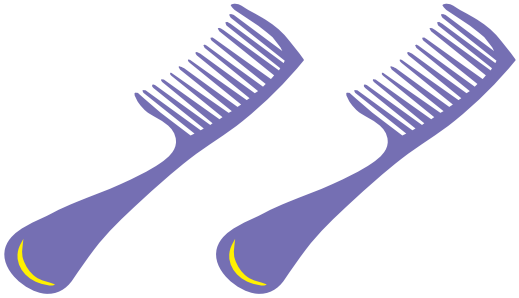

_____ combs

3.

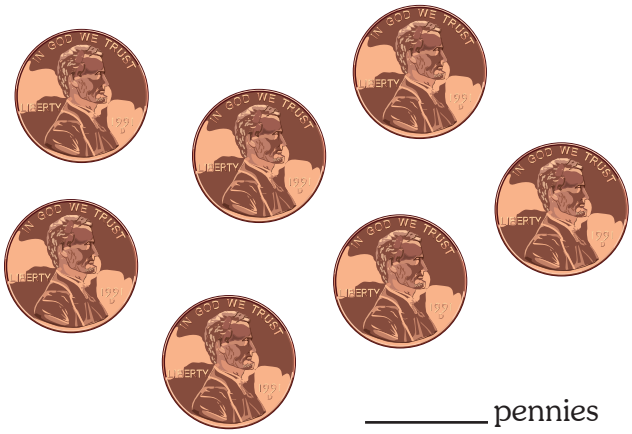

_____ pennies

4.

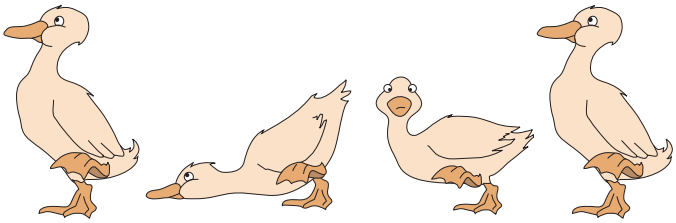

_____ ducklings

5.

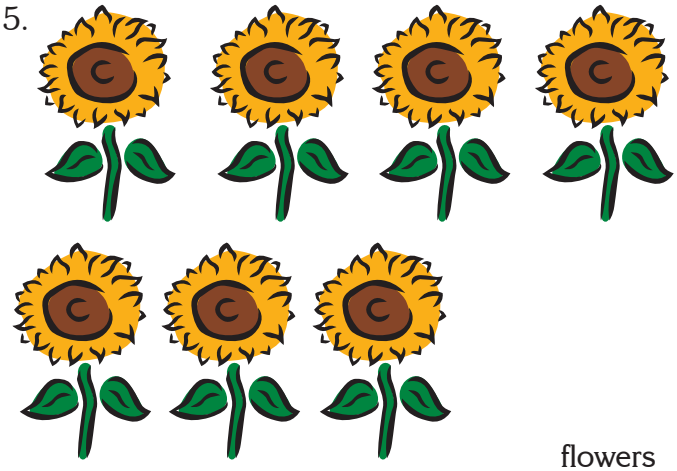

_____ flowers

6.

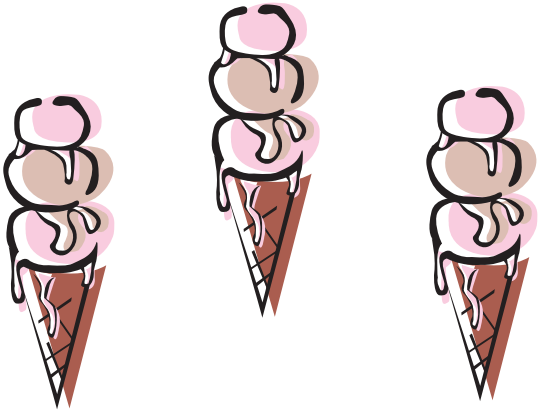

_____ ice cream cones